Add by counting on

1

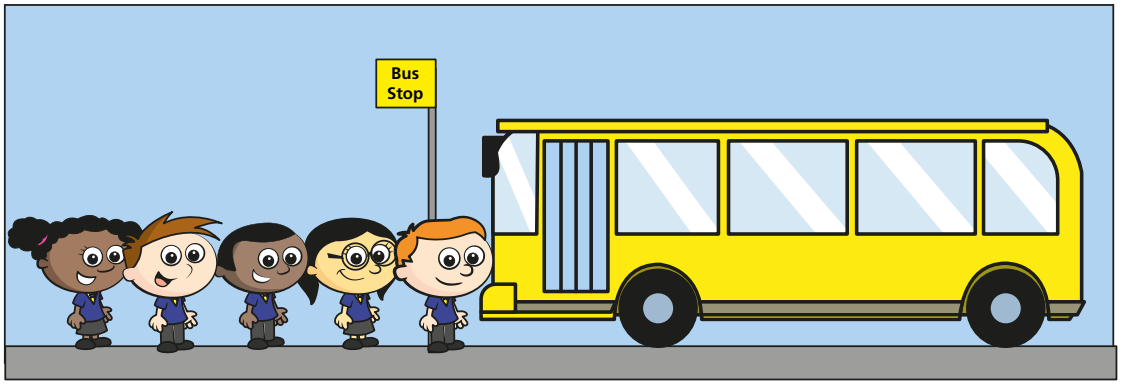

There are 9 children on the bus.

5 more children get on the bus.

How many children are on the bus now?

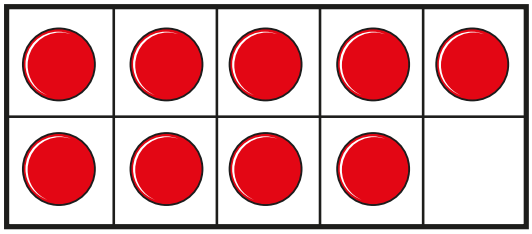

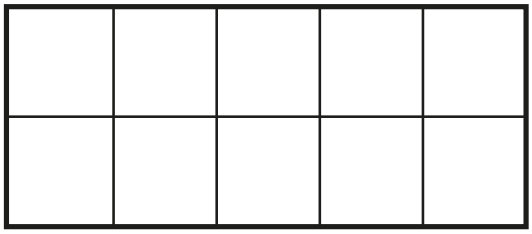

Complete the ten frames and the sentences.

$\square + \square = \square$

There are $\square$ children on the bus now.

2 Eva has 4 coins.

Jack gives her 7 more coins.

How many coins does Eva have now?

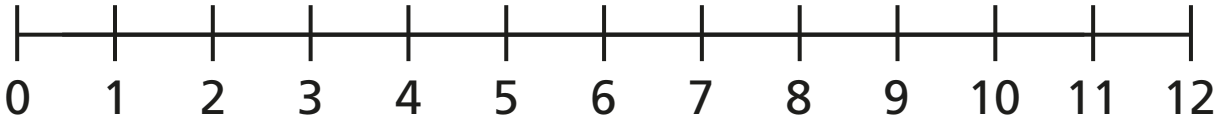

Draw on the number line and complete the sentences.

☐ + ☐ = ☐

Eva has ☐ coins now.

3 Ron and Mo are working out 3 + 11 on a number line.

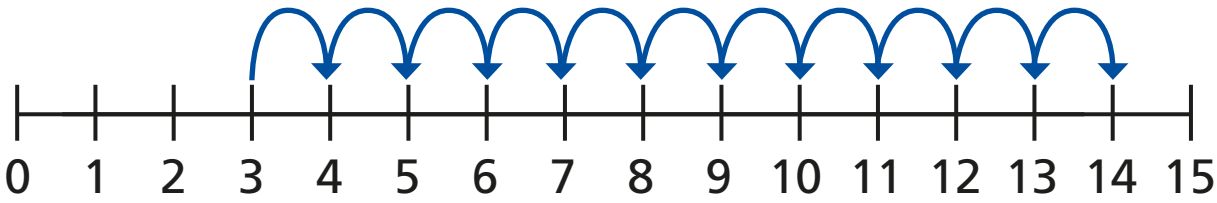

Ron's method

Mo's method

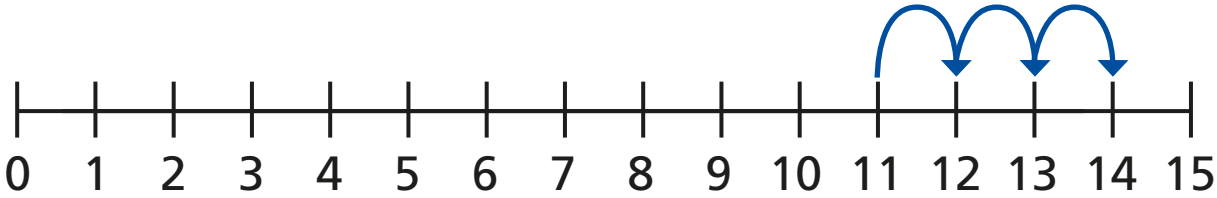

What is the same and what is different?

Use the number lines to work out the additions.

a)

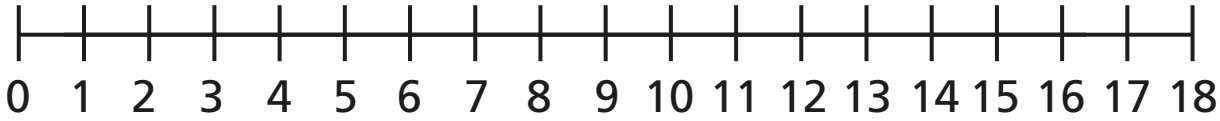

2 + 13 = ☐

b)

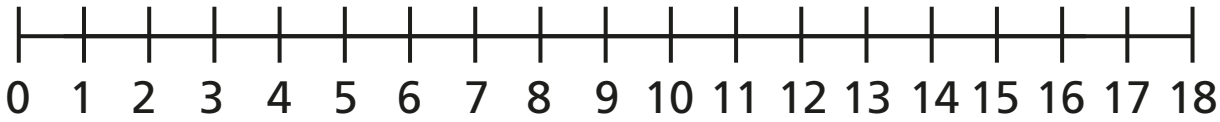

4 + 9 = ☐

c)

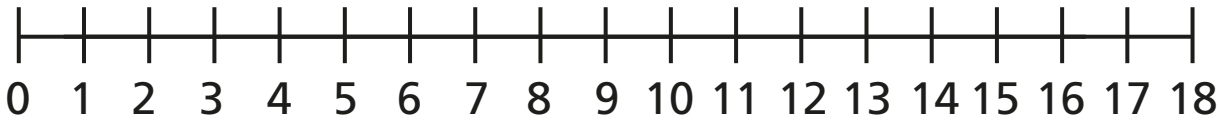

1 + 17 = ☐

© White Rose Maths 2019