Count faces on 3D shapes

1

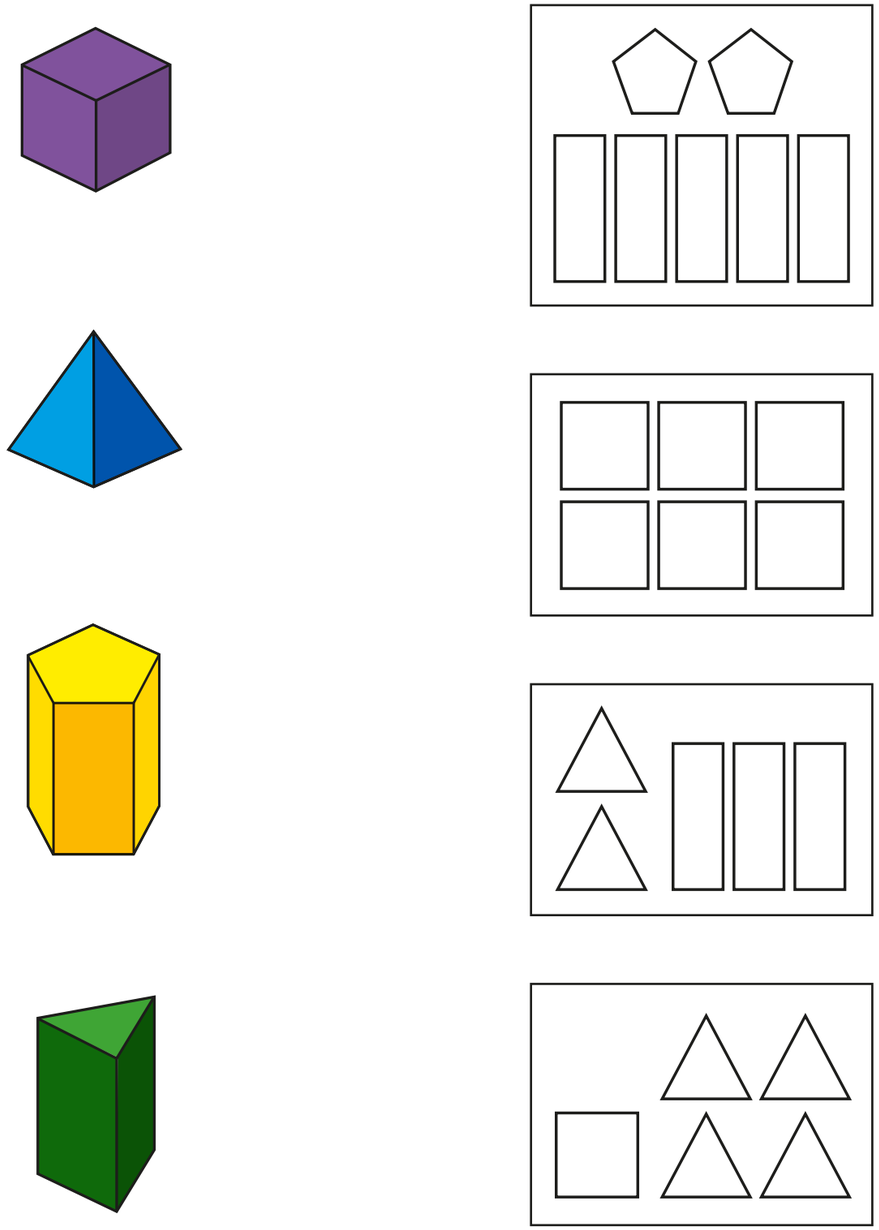

Match the shapes to the faces.

2 Complete the table.

Shape	Name	Number of faces
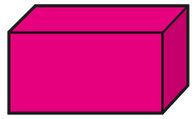		
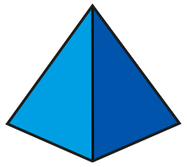		
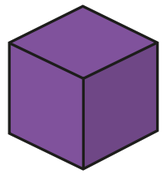		
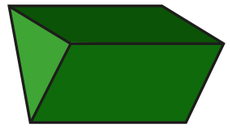		

3

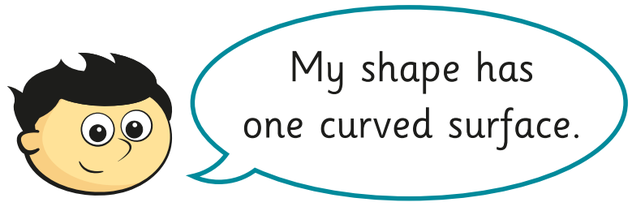

What shape is Jack describing? _____

© White Rose Maths 2019

4 Match the description to the shape.

1 circular face and 1 curved surface

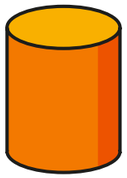

2 circular faces and 1 curved surface

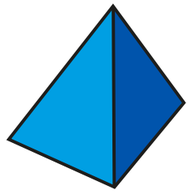

4 triangular faces

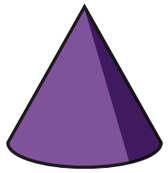

5

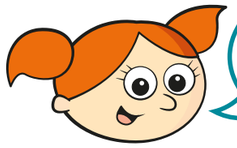

A cube is the only 3D shape with 6 faces.

Alex has made a mistake.

Name another 3D shape that has 6 faces.

_____

6

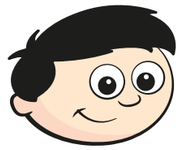

Dexter has 5 of the same 3D shapes.

In total, my shapes have 10 circular faces.

What shapes has Dexter got?

Dexter has got 5 _____

7 Dora wants to put a sticker on each face of some cubes.

She has 60 stickers.

How many cubes can she cover in stickers?

Dora can cover ☐ cubes in stickers.

© White Rose Maths 2019